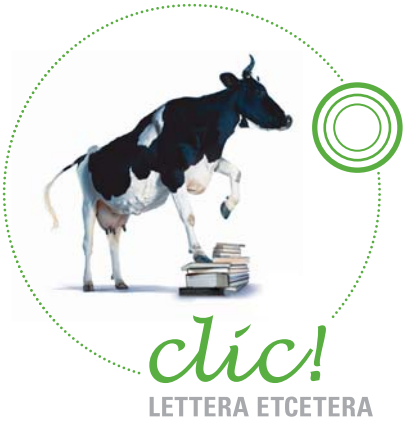

Geometria | Cubo

Nome: .....

Disegna le linee evidenziate in grassetto nello sviluppo del cubo.

a)

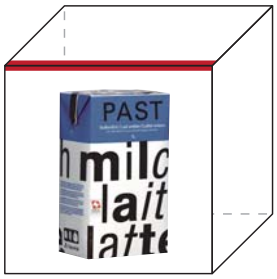

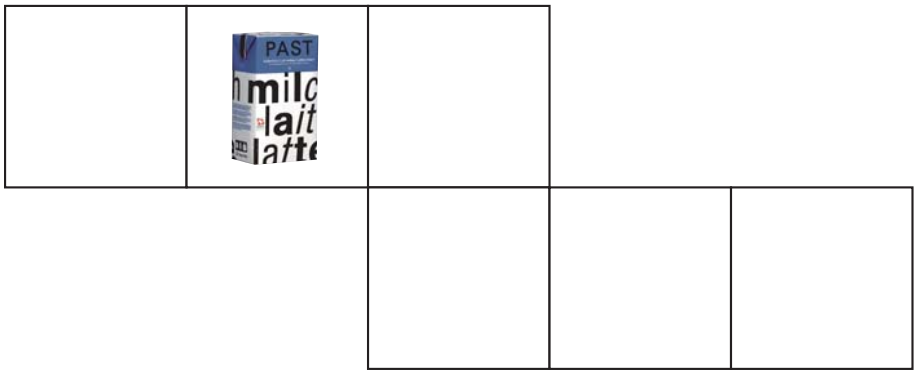

b)

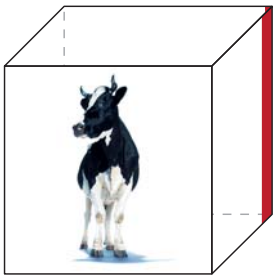

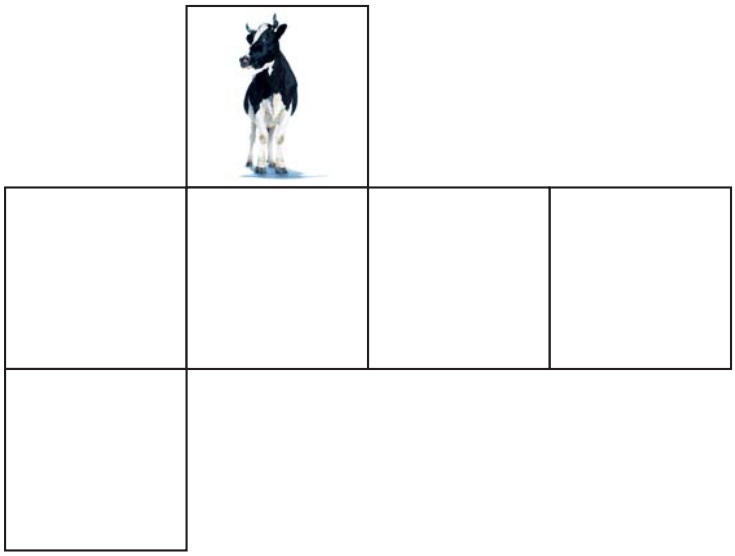

c)

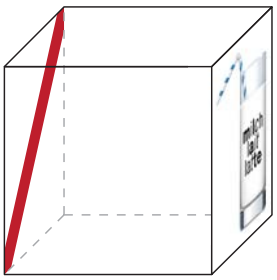

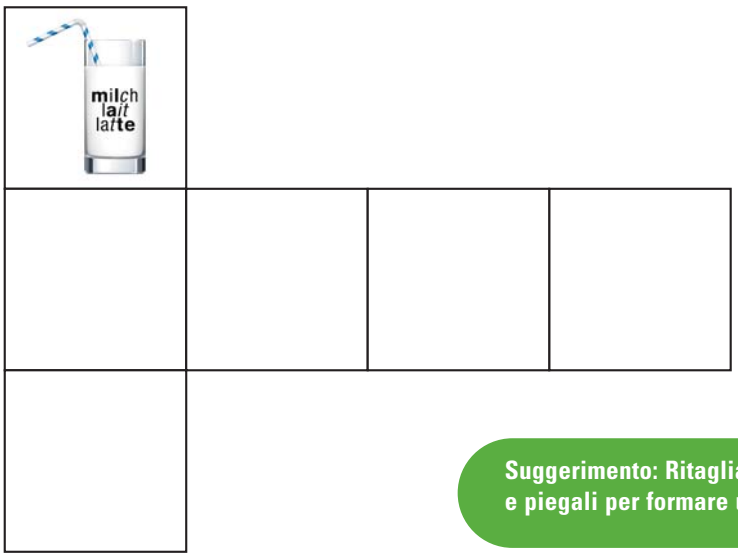

Suggerimento: Ritaglia gli sviluppi e piegali per formare un cubo.

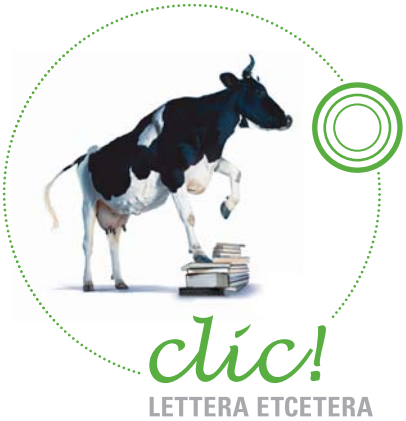

Geometria | Cubo

Soluzione

a)

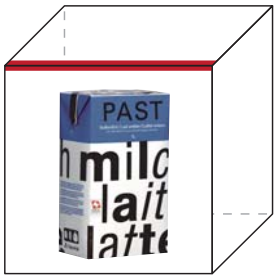

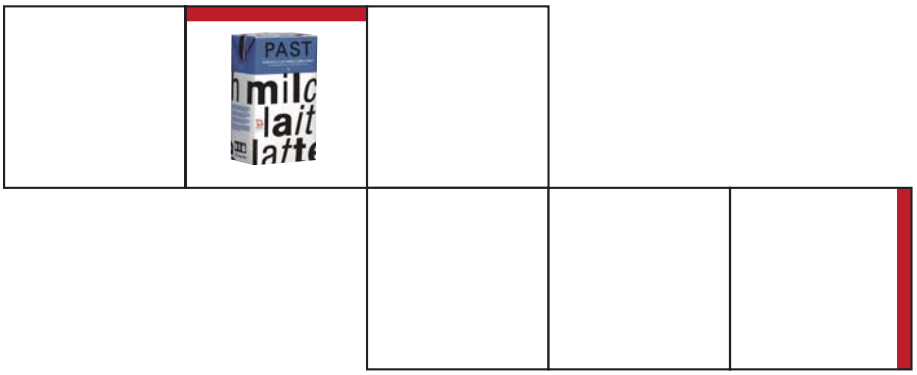

b)

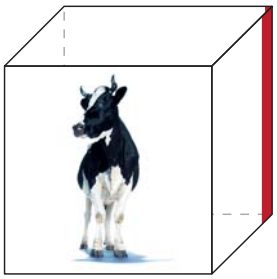

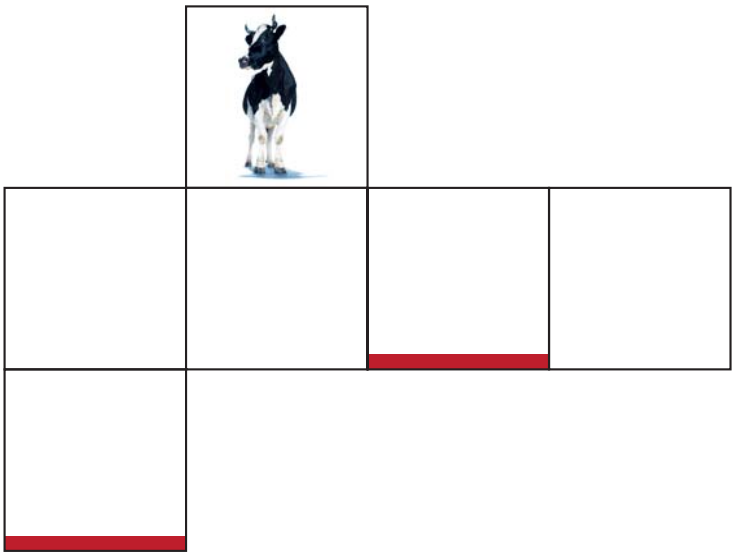

c)

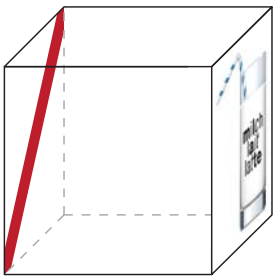

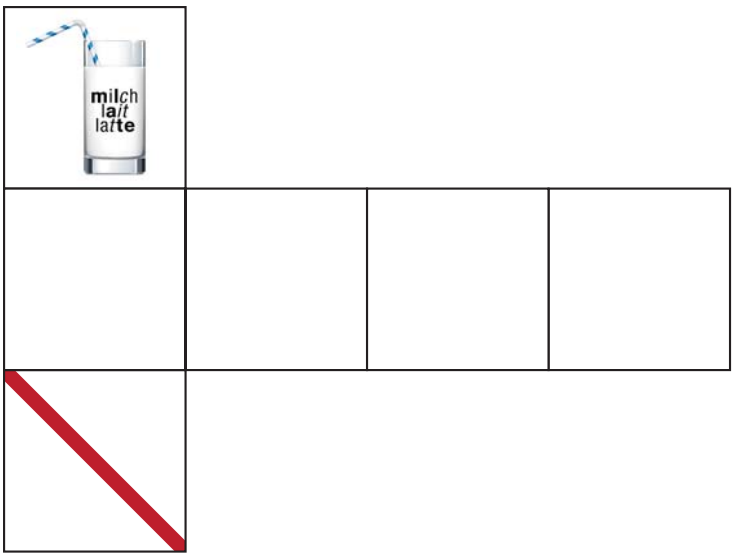